1–

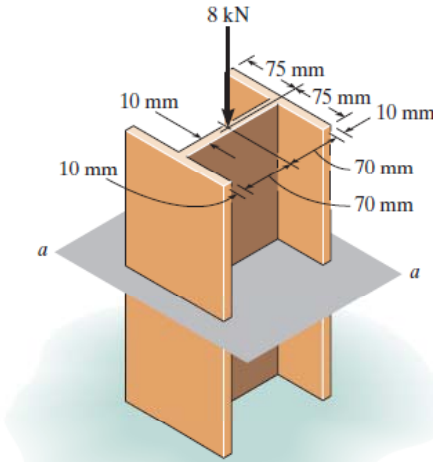

31. The column is subjected to an axial force of 8 kN, which is applied through the centroid of the cross-sectional area. Determine the average normal stress acting at section *a–a*. Show this distribution of stress acting over the area's cross section.

***1–**

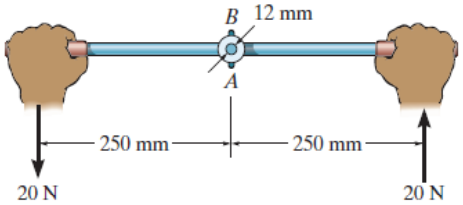

32. The lever is held to the fixed shaft using a tapered pin *AB*, which has a mean diameter of 6 mm. If a couple is applied to the lever, determine the average shear stress in the pin between the pin and lever.

•1–

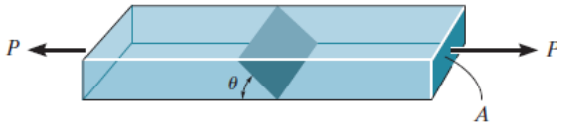

33. The bar has a cross-sectional area *A* and is subjected to the axial load *P*. Determine the average normal and average shear stresses acting over the shaded section, which is oriented at θ from the horizontal. Plot the variation of these stresses as a function of θ ($0 \le \theta \le 90°$).

1–

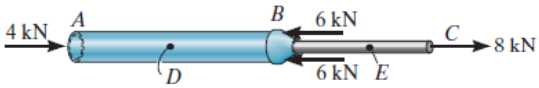

34. The built-up shaft consists of a pipe *AB* and solid rod *BC*. The pipe has an inner diameter of 20 mm and outer diameter of 28 mm. The rod has a diameter of 12 mm. Determine the average normal stress at points *D* and *E* and represent the stress on a volume element located at each of these points.

1–

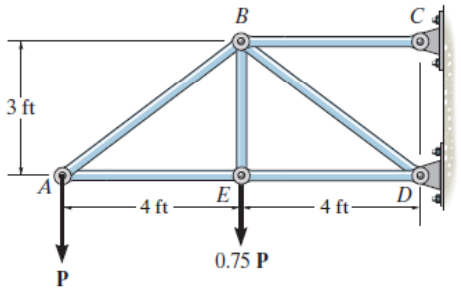

35. The bars of the truss each have a cross-sectional area of 1.25 in^2. Determine the average normal stress in each member due to the loading $P = 8$ kip. State whether the stress is tensile or compressive.

***1–**

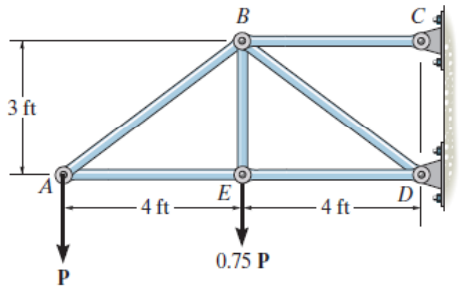

36. The bars of the truss each have a cross-sectional area of 1.25 in^2. If the maximum average normal stress in any bar is not to exceed 20 ksi, determine the maximum magnitude *P* of the loads that can be applied to the truss.

•**1–**

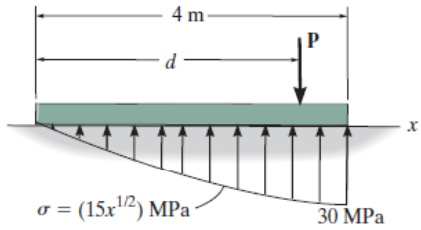

37. The plate has a width of 0.5 m. If the stress distribution at the support varies as shown, determine the force **P** applied to the plate and the distance *d* to where it is applied.

1–

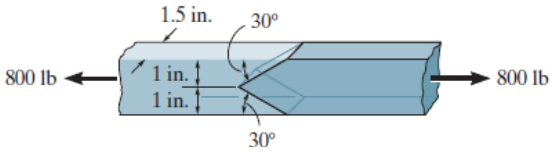

38. The two members used in the construction of an aircraft fuselage are joined together using a 30° fish-mouth weld. Determine the average normal and average shear stress on the plane of each weld. Assume each inclined plane supports a horizontal force of 400 lb.

1–

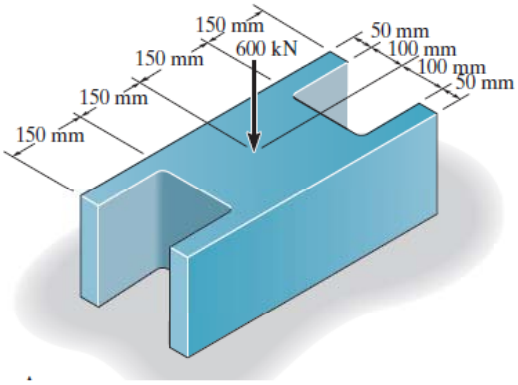

39. If the block is subjected to the centrally applied force of 600 kN, determine the average normal stress in the material. Show the stress acting on a differential volume element of the material.

***1–**

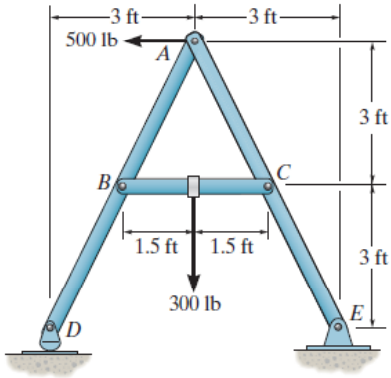

40. The pins on the frame at *B* and *C* each have a diameter of 0.25 in. If these pins are subjected to *double shear*, determine the average shear stress in each pin.

•**1–**

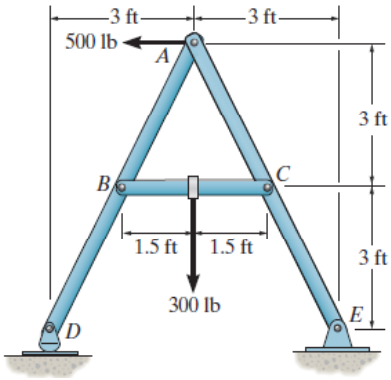

41. Solve Prob. 1–40 assuming that pins *B* and *C* are subjected to *single shear*.

1–

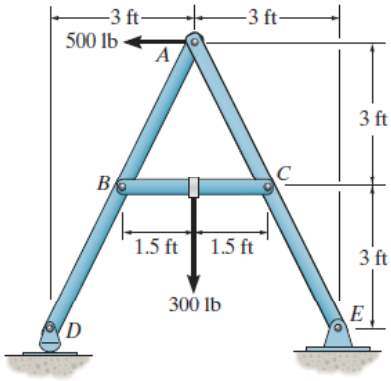

42. The pins on the frame at D and E each have a diameter of 0.25 in. If these pins are subjected to *double shear,* determine the average shear stress in each pin.

1–

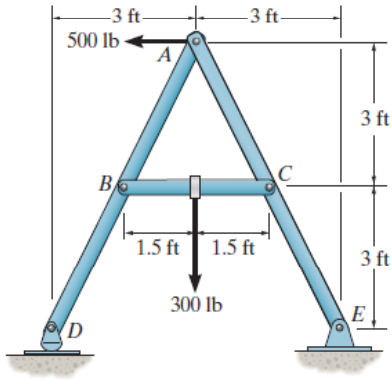

43. Solve Prob. 1–42 assuming that pins D and E are subjected to *single shear.*

***1–**

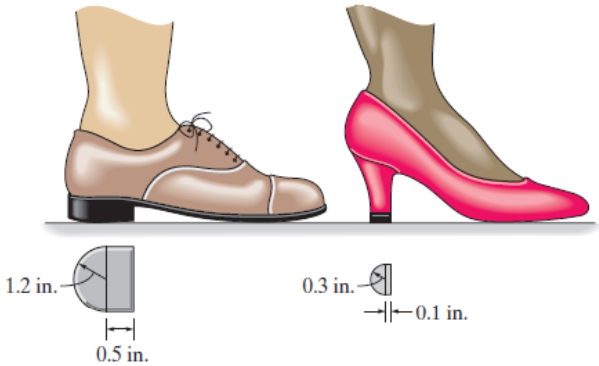

44. A 175-lb woman stands on a vinyl floor wearing stiletto high-heel shoes. If the heel has the dimensions shown, determine the average normal stress she exerts on the floor and compare it with the average normal stress developed when a man having the same weight is wearing flat-heeled shoes. Assume the load is applied slowly, so that dynamic effects can be ignored. Also, assume the entire weight is supported only by the heel of one shoe.

•1–

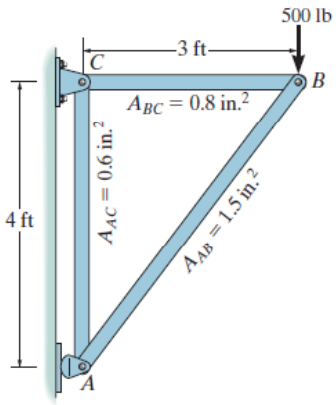

45. The truss is made from three pin-connected members having the cross-sectional areas shown in the figure. Determine the average normal stress developed in each member when the truss is subjected to the load shown. State whether the stress is tensile or compressive.

1–

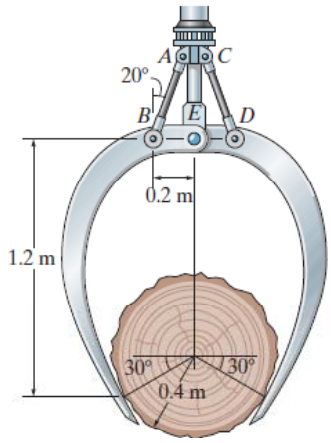

46. Determine the average normal stress developed in links AB and CD of the smooth two-tine grapple that supports the log having a mass of 3 Mg. The cross-sectional area of each link is 400 mm^2.

1–

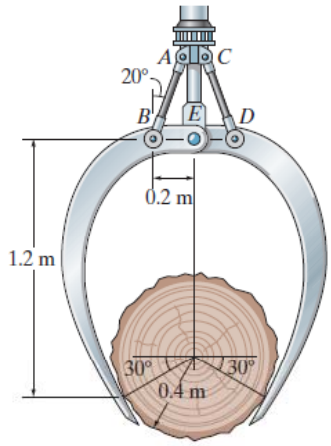

47. Determine the average shear stress developed in pins A and B of the smooth two-tine grapple that supports the log having a mass of 3 Mg. Each pin has a diameter of 25 mm and is subjected to double shear.

***1–**

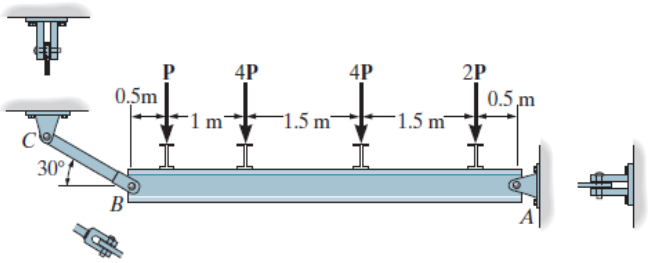

48. The beam is supported by a pin at A and a short link BC. If $P = 15$ kN, determine the average shear stress developed in the pins at A, B, and C. All pins are in double shear as shown, and each has a diameter of 18 mm.

•1–

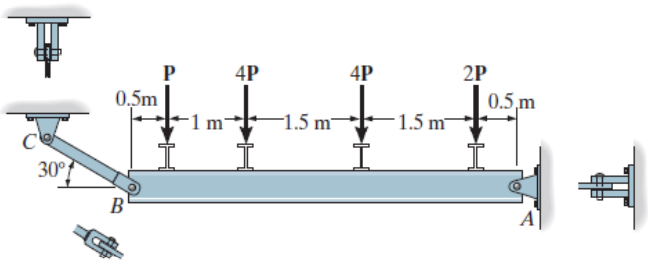

49. The beam is supported by a pin at A and a short link BC. Determine the maximum magnitude P of the loads the beam will support if the average shear stress in each pin is not to exceed 80 MPa. All pins are in double shear as shown, and each has a diameter of 18 mm.

1–

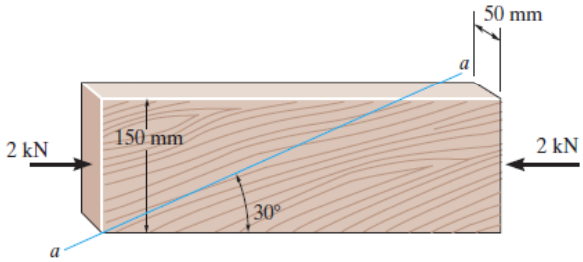

50. The block is subjected to a compressive force of 2 kN. Determine the average normal and average shear stress developed in the wood fibers that are oriented along section a–a at 30° with the axis of the block.

1–

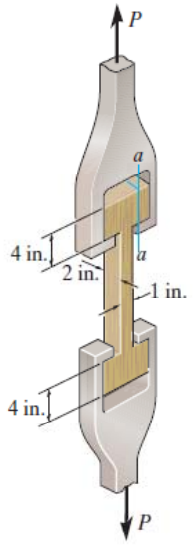

51. During the tension test, the wooden specimen is subjected to an average normal stress of 2 ksi. Determine the axial force **P** applied to the specimen. Also, find the average shear stress developed along section *a–a* of the specimen.

***1–**

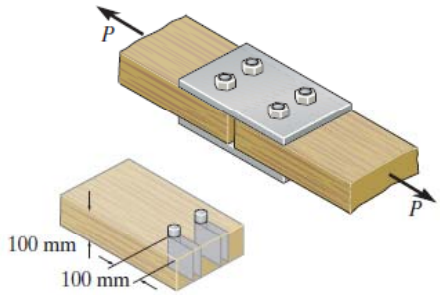

52. If the joint is subjected to an axial force of $P = 9$ kN, determine the average shear stress developed in each of the 6-mm diameter bolts between the plates and the members and along each of the four shaded shear planes.

•1–

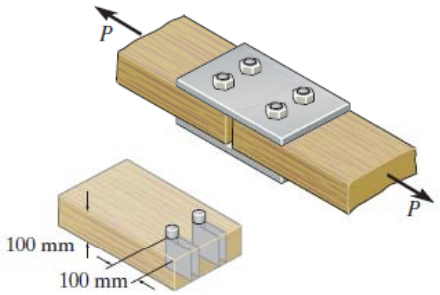

53. The average shear stress in each of the 6-mm diameter bolts and along each of the four shaded shear planes is not allowed to exceed 80 MPa and 500 kPa, respectively. Determine the maximum axial force **P** that can be applied to the joint.

1–

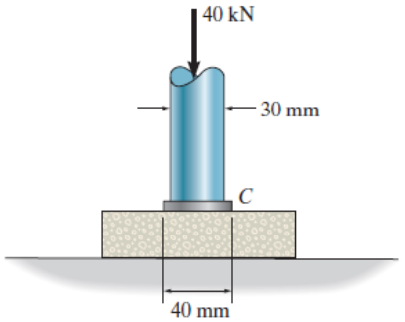

54. The shaft is subjected to the axial force of 40 kN. Determine the average bearing stress acting on the collar *C* and the normal stress in the shaft.

1–

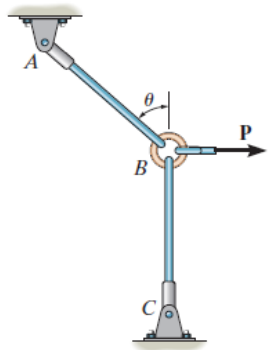

55. Rods AB and BC each have a diameter of 5 mm. If the load of $P = 2$ kN is applied to the ring, determine the average normal stress in each rod if $\theta = 60°$.

***1–**

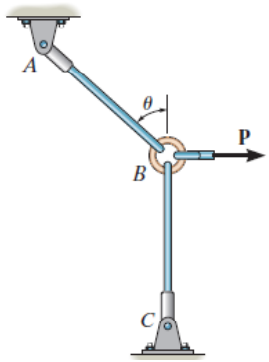

56. Rods AB and BC each have a diameter of 5 mm. Determine the angle θ of rod BC so that the average normal stress in rod AB is 1.5 times that in rod BC. What is the load **P** that will cause this to happen if the average normal stress in each rod is not allowed to exceed 100 MPa?

•1–

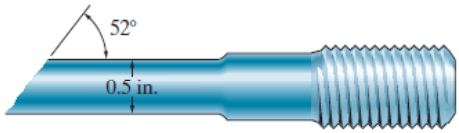

57. The specimen failed in a tension test at an angle of 52° when the axial load was 19.80 kip. If the diameter of the specimen is 0.5 in., determine the average normal and average shear stress acting on the area of the inclined failure plane. Also, what is the average normal stress acting on the *cross section* when failure occurs?

1–

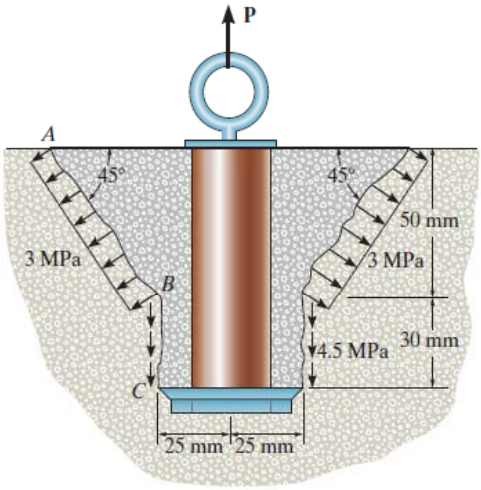

58. The anchor bolt was pulled out of the concrete wall and the failure surface formed part of a frustum and cylinder. This indicates a shear failure occurred along the cylinder BC and tension failure along the frustum AB. If the shear and normal stresses along these surfaces have the magnitudes shown, determine the force **P** that must have been applied to the bolt.

1–

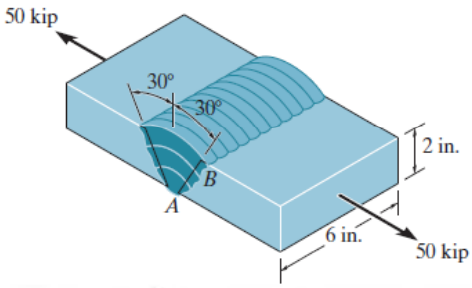

59. The open square butt joint is used to transmit a force of 50 kip from one plate to the other. Determine the average normal and average shear stress components that this loading creates on the face of the weld, section AB.

***1–**

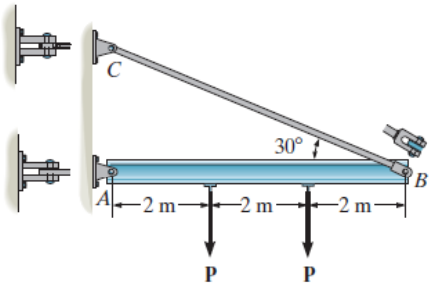

60. If $P = 20$ kN, determine the average shear stress developed in the pins at A and C. The pins are subjected to double shear as shown, and each has a diameter of 18 mm.

•1–

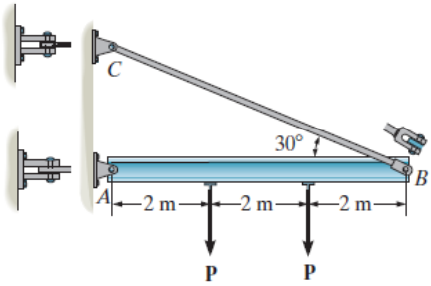

61. Determine the maximum magnitude P of the load the beam will support if the average shear stress in each pin is not to allowed to exceed 60 MPa. All pins are subjected to double shear as shown, and each has a diameter of 18 mm.

1–

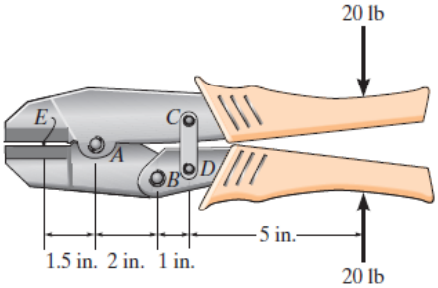

62. The crimping tool is used to crimp the end of the wire E. If a force of 20 lb is applied to the handles, determine the average shear stress in the pin at A. The pin is subjected to double shear and has a diameter of 0.2 in. Only a vertical force is exerted on the wire.

1–

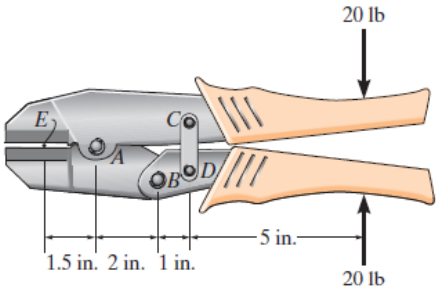

63. Solve Prob. 1–62 for pin B. The pin is subjected to double shear and has a diameter of 0.2 in.

***1–**

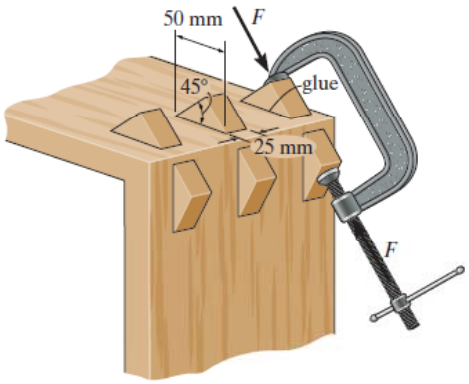

64. The triangular blocks are glued along each side of the joint. A C-clamp placed between two of the blocks is used to draw the joint tight. If the glue can withstand a maximum average shear stress of 800 kPa, determine the maximum allowable clamping force **F**.

•**1–**

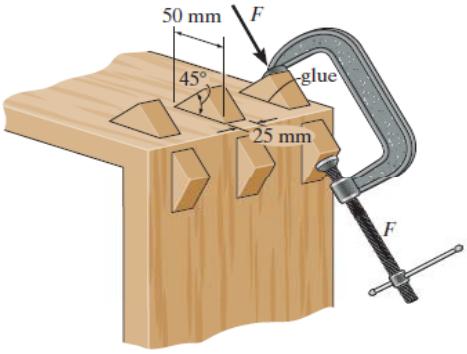

65. The triangular blocks are glued along each side of the joint. A C-clamp placed between two of the blocks is used to draw the joint tight. If the clamping force is $F = 900$ N, determine the average shear stress developed in the glued shear plane.

1–

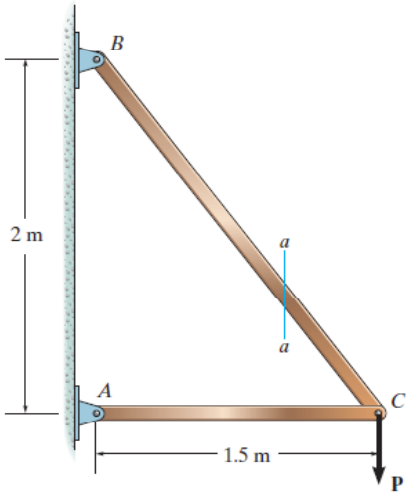

66. Determine the largest load **P** that can be a applied to the frame without causing either the average normal stress or the average shear stress at section a–a to exceed $\sigma = 150$ MPa and $\tau = 60$ MPa, respectively. Member CB has a square cross section of 25 mm on each side.

1–

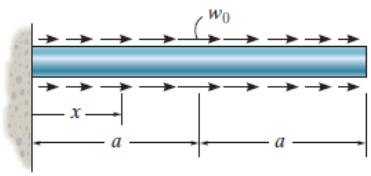

67. The prismatic bar has a cross-sectional area A. If it is subjected to a distributed axial loading that increases linearly from $w = 0$ at $x = 0$ to $w = w_0$ at $x = a$, and then decreases linearly to $w = 0$ at $x = 2a$, determine the average normal stress in the bar as a function of x for $0 \le x < a$.

***1–**

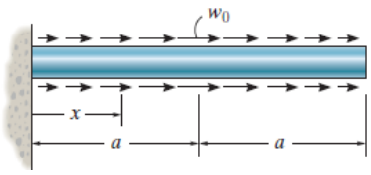

68. The prismatic bar has a cross-sectional area A. If it is subjected to a distributed axial loading that increases linearly from $w = 0$ at $x = 0$ to $w = w_0$ at $x = a$, and then decreases linearly to $w = 0$ at $x = 2a$, determine the average normal stress in the bar as a function of x for $a < x \le 2a$.

•**1–**

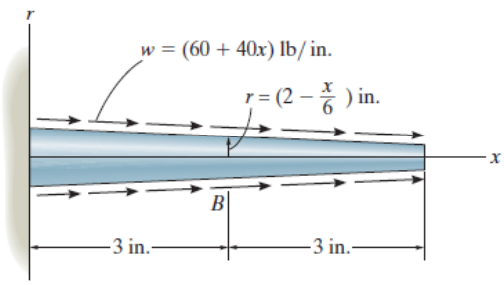

69. The tapered rod has a radius of $r = (2 - x/6)$ in. and is subjected to the distributed loading of $w = (60 + 40x)$ lb/in. Determine the average normal stress at the center of the rod, B.

1–

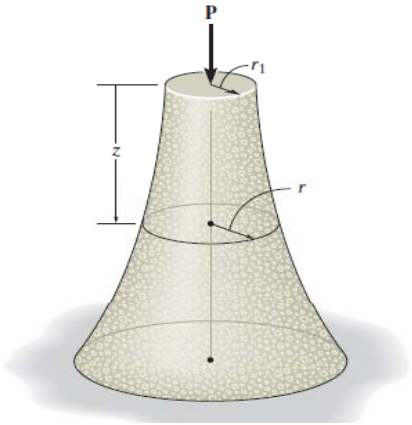

70. The pedestal supports a load **P** at its center. If the material has a mass density ρ, determine the radial dimension r as a function of z so that the average normal stress in the pedestal remains constant. The cross section is circular.

1–

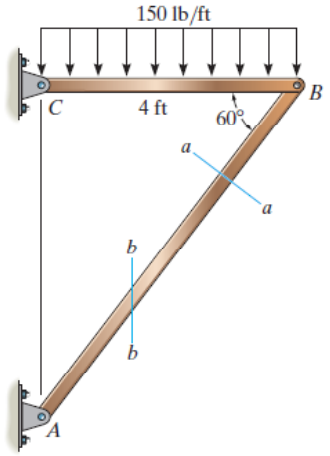

71. Determine the average normal stress at section a–a and the average shear stress at section b–b in member AB. The cross section is square, 0.5 in. on each side.